**SET-4**

**Series %BAB%**

प्रश्न-पत्र कोड
Q.P. Code **465**

रोल नं.
Roll No. | | | | | | | | |

परीक्षार्थी प्रश्न-पत्र कोड को उत्तर-पुस्तिका के मुख-पृष्ठ पर अवश्य लिखें ।
Candidates must write the Q.P. Code on the title page of the answer-book.

- कृपया जाँच कर लें कि इस प्रश्न-पत्र में मुद्रित पृष्ठ **11** हैं ।
- प्रश्न-पत्र में दाहिने हाथ की ओर दिए गए प्रश्न-पत्र कोड को परीक्षार्थी उत्तर-पुस्तिका के मुख-पृष्ठ पर लिखें ।
- कृपया जाँच कर लें कि इस प्रश्न-पत्र में **14** प्रश्न हैं ।
- **कृपया प्रश्न का उत्तर लिखना शुरू करने से पहले, उत्तर-पुस्तिका में प्रश्न का क्रमांक अवश्य लिखें ।**
- इस प्रश्न-पत्र को पढ़ने के लिए 15 मिनट का समय दिया गया है । प्रश्न-पत्र का वितरण पूर्वाह्न में 10.15 बजे किया जाएगा । 10.15 बजे से 10.30 बजे तक छात्र केवल प्रश्न-पत्र को पढ़ेंगे और इस अवधि के दौरान वे उत्तर-पुस्तिका पर कोई उत्तर नहीं लिखेंगे ।
- Please check that this question paper contains **11** printed pages.
- Q.P. Code given on the right hand side of the question paper should be written on the title page of the answer-book by the candidate.
- Please check that this question paper contains **14** questions.
- **Please write down the serial number of the question in the answer-book before attempting it.**
- 15 minute time has been allotted to read this question paper. The question paper will be distributed at 10.15 a.m. From 10.15 a.m. to 10.30 a.m., the students will read the question paper only and will not write any answer on the answer-book during this period.

# व्यवहारिक गणित

# APPLIED MATHEMATICS

*निर्धारित समय : 2 घण्टे* | *अधिकतम अंक : 40*

*Time allowed : 2 hours* | *Maximum Marks : 40*



Get More Learning Materials Here : CLICK HERE www.studentbro.in

***सामान्य निर्देश :***

*निम्नलिखित निर्देशों को बहुत सावधानी से पढ़िए और उनका सख़्ती से पालन कीजिए :*

*(i)* *इस प्रश्न-पत्र के तीन खण्ड है –* ***खण्ड क, ख*** *तथा* ***ग*** *हैं ।*

*(ii)* *प्रत्येक खण्ड* ***अनिवार्य*** *है ।*

*(iii)* ***खण्ड – क*** *में* ***6*** *लघु-उत्तर–I प्रकार के प्रश्न हैं जिनमें प्रत्येक के* ***2*** *अंक हैं ।*

*(iv)* ***खण्ड – ख*** *में* ***4*** *लघु-उत्तर–II प्रकार के प्रश्न हैं जिनमें प्रत्येक के* ***3*** *अंक हैं ।*

*(v)* ***खण्ड – ग*** *में* ***4*** *दीर्घ-उत्तरीय प्रश्न हैं जिनमें प्रत्येक के* ***4*** *अंक हैं ।*

*(vi)* *कुछ प्रश्नों के आंतरिक विकल्प दिया गया है ।*

## खण्ड क

*प्रश्न संख्या* ***1*** *से* ***6*** *तक प्रत्येक प्रश्न के* ***2*** *अंक हैं ।*

**1.** (क) मान ज्ञात कीजिए : *2*

$$\int_0^1 \frac{xe^x}{(x+1)^2}\,dx$$

**अथवा**

(ख) निम्न अवकल समीकरण को हल कीजिए : *2*

$$\frac{dy}{dx} = e^{x+y} + x^2e^y$$

**2.** ₹ 18,000 के अनंत-काल (perpetuity), जो 6 माह बाद देय है, का वर्तमान मान ज्ञात कीजिए जबकि धनराशि, 8% वार्षिक चक्रवृद्धि ब्याज अर्जित करती है जबकि ब्याज अर्धवार्षिक संचित होता है । *2*



Get More Learning Materials Here : CLICK HERE www.studentbro.in

***General Instructions :***

*Read the following instructions very carefully and strictly follow them :*

*(i)* *This question paper contains* ***three*** *sections –* ***Section A, B*** *and* ***C****.*

*(ii)* *Each section is* ***compulsory****.*

*(iii)* ***Section – A*** *has* ***6*** *short answer type-I questions of* ***2*** *marks each.*

*(iv)* ***Section – B*** *has* ***4*** *short answer type-II questions of* ***3*** *marks each.*

*(v)* ***Section – C*** *has* ***4*** *long answer type questions of* ***4*** *marks each.*

*(vi)* *There is an internal choice in some questions.*

## SECTION A

*Questions number* ***1*** *to* ***6*** *carry* ***2*** *marks each.*

**1.** (a) Evaluate : *2*

$$\int_0^1 \frac{xe^x}{(x+1)^2}\,dx$$

**OR**

(b) Solve the following differential equation : *2*

$$\frac{dy}{dx} = e^{x+y} + x^2e^y$$

**2.** Find the present value of a perpetuity of ₹ 18,000 payable at the end of 6 months, if the money is worth 8% p.a. compounded semi-annually. *2*



Get More Learning Materials Here : CLICK HERE www.studentbro.in

3. (क) 10% वार्षिक चक्रवृद्धि नाममात्र दर की समान प्रभावी दर ज्ञात कीजिए, जबकि दर मासिक चक्रवद्धि ब्याज से संचित होती है । 2

[दिया गया है कि : $(1{\cdot}00833)^{12} = 1{\cdot}1047$]

**अथवा**

(ख) अभय एक मोबाइल फोन ₹ 30,000 का खरीदता है । 3 वर्ष पश्चात् इस मोबाइल फोन का स्क्रैप मूल्य ₹ 3,000 होने का अनुमान है । रैखिक मूल्यह्रास विधि के प्रयोग से, 2 वर्ष पश्चात् इस मोबाइल फोन का पुस्तक मूल्य ज्ञात कीजिए । 2

4. निम्न परिकल्पना पर विचार कीजिए :

$H_0 : \mu = 35$

$H_1 : \mu \neq 35$

81 मदों के एक नमूने का माध्य 37·5 और मानक विचलन 5 है । 5% सार्थकता के स्तर पर परिकल्पना का परीक्षण कीजिए । 2

[दिया गया है कि : दो-पूँछ परीक्षण के लिए 5% सार्थकता स्तर पर Z का क्रांतिक मान 1·96 है]

5. चेरापूँजी, मेघालय के लिए वार्षिक वर्षा (मिमी में) निम्न सारणी में अभिलिखित है :

| वर्ष | वर्षा (मिमी में) |
|---|---|
| 2001 | 1·2 |
| 2002 | 1·9 |
| 2003 | 2 |
| 2004 | 1·4 |
| 2005 | 2·1 |
| 2006 | 1·3 |
| 2007 | 1·8 |
| 2008 | 1·1 |
| 2009 | 1·3 |

3-वर्षीय गतिमान माध्य द्वारा वर्षा की प्रवृत्ति ज्ञात कीजिए । 2



Get More Learning Materials Here : CLICK HERE www.studentbro.in

**3.** (a) Find the effective rate which is equivalent to nominal rate of 10% p.a. compounded monthly. *2*

[Given that : $(1{\cdot}00833)^{12} = 1{\cdot}1047$]

**OR**

(b) Abhay bought a mobile phone for ₹ 30,000. The mobile phone is estimated to have a scrap value of ₹ 3,000 after a span of 3 years. Using the linear depreciation method, find the book value of the mobile phone at the end of 2 years. *2*

**4.** Consider the following hypothesis :

$H_0 : \mu = 35$

$H_1 : \mu \neq 35$

A sample of 81 items is taken whose mean is 37·5 and the standard deviation is 5. Test the hypothesis at 5% level of significance. *2*

[Given : Critical value of Z for a two-tailed test at 5% level of significance is 1·96]

**5.** The following table shows the annual rainfall (in mm) recorded for Cherrapunji, Meghalaya :

| Year | Rainfall (in mm) |
|---|---|
| 2001 | 1·2 |
| 2002 | 1·9 |
| 2003 | 2 |
| 2004 | 1·4 |
| 2005 | 2·1 |
| 2006 | 1·3 |
| 2007 | 1·8 |
| 2008 | 1·1 |
| 2009 | 1·3 |

Determine the trend of rainfall by 3-year moving average. *2*



Get More Learning Materials Here : CLICK HERE www.studentbro.in

**6.** निम्न व्यवरोधों के अंतर्गत

$$x - y \leq -1$$
$$-x + y \leq 0$$
$$x, y \geq 0$$

$z = 3x + 4y$ का अधिकतमीकरण कीजिए, यदि संभव हो । *2*

## खण्ड ख

*प्रश्न संख्या **7** से **10** तक प्रत्येक प्रश्न के **3** अंक हैं ।*

**7.** (क) एक वस्तु का पूर्ति फलन $100p = (x + 20)^2$ है । इसका उत्पादक अधिशेष (PS) ज्ञात कीजिए, जब बाज़ार भाव ₹ 25 है । *3*

**अथवा**

(ख) ज्ञात कीजिए : *3*

$$\int \frac{2x^2 + 1}{x^2 - 3x + 2} dx$$

**8.** निम्न आँकड़ों के लिए न्यूनतम वर्गों की विधि से एक सरल रेखीय प्रवृत्ति फिट कीजिए और वर्ष 2008 के लिए प्रवृत्ति मान ज्ञात कीजिए : *3*

| वर्ष | उत्पादन (लाख टनों में) |
|---|---|
| 2001 | 30 |
| 2002 | 35 |
| 2003 | 36 |
| 2004 | 32 |
| 2005 | 37 |
| 2006 | 40 |
| 2007 | 36 |



Get More Learning Materials Here : CLICK HERE www.studentbro.in

**6.** Maximize $z = 3x + 4y$, if possible,

subject to the constraints :

$$x - y \leq -1$$
$$-x + y \leq 0$$
$$x, y \geq 0$$ *2*

## SECTION B

*Questions number **7** to **10** carry **3** marks each.*

**7.** (a) The supply function of a commodity is $100p = (x + 20)^2$. Find the Producer's Surplus (PS), when the market price is ₹ 25. *3*

**OR**

(b) Find : *3*

$$\int \frac{2x^2 + 1}{x^2 - 3x + 2} dx$$

**8.** Fit a straight line trend by the method of least squares and find the trend value for the year 2008 for the following data : *3*

| Year | Production (in lakh tonnes) |
|---|---|
| 2001 | 30 |
| 2002 | 35 |
| 2003 | 36 |
| 2004 | 32 |
| 2005 | 37 |
| 2006 | 40 |
| 2007 | 36 |



Get More Learning Materials Here : CLICK HERE www.studentbro.in

**9.** एक स्वचालित पैकिंग मशीन से दस डिब्बे यादृच्छया लिए गए । इनका औसत शुद्ध वज़न 11·8 किलोग्राम और मानक विचलन 0·15 किलोग्राम है । क्या 12 किलोग्राम के इरादतन माध्य से यह नमूना माध्य, सार्थकता के स्तर पर, भिन्न है ? *3*

[दिया गया है कि d.f. = 9 के लिए $t_{0\cdot05} = 2\cdot26$]

**10.** मधु अपनी पुरानी कार, जिसकी कीमत ₹ 1,50,000 लगाई गई है, देकर एक नई कार जिसका मूल्य ₹ 6,50,000 है, खरीदती है । वह ₹ x का अग्रिम भुगतान करती है और बची राशि का भुगतान ₹ 21,000 की 20 मासिक समान किस्तों में करती है । उसे 9% वार्षिक दर के ब्याज का प्रस्ताव दिया जाता है । x का मान ज्ञात कीजिए । *3*

[दिया गया है : $(1\cdot0075)^{-20} = 0\cdot86118985$]

## खण्ड ग

*प्रश्न संख्या **11** से **14** तक प्रत्येक प्रश्न के **4** अंक हैं ।*

**11.** किसी जीवाणु समूह में जीवाणुओं की वृद्धि की दर उनकी उपस्थित संख्या के समानुपाती है । यह पाया जाता है कि 3 घंटों के पश्चात् जीवाणुओं की संख्या 10,000 तथा 5 घंटों के पश्चात् यह संख्या 40,000 है । शुरुआत में उपस्थित जीवाणुओं की संख्या ज्ञात कीजिए । *4*

**12.** (क) ₹ 5,00,000 के उधार, जिसकी ब्याज की दर 10% वार्षिक है, तथा समय 5 वर्ष है, के लिए 'फ्लैट दर प्रणाली' से EMI ज्ञात कीजिए । *4*

**अथवा**

(ख) ₹ 2,00,000 मूल्य की एक मशीन की प्रभावी आयु 7 वर्ष है और इस मशीन का स्क्रैप मूल्य ₹ 30,000 है । कम्पनी कितनी धनराशि ऋण शोधन निधि में रखे, जिससे 5% वार्षिक की कमाई होती है, जिससे कि कम्पनी इस मशीन को उसकी उपयोगी आयु के उपरांत बदल सके ? मान लीजिए कि 7 वर्षों बाद नई मशीन का मूल्य ₹ 3,00,000 होगा । *4*

[दिया गया है : $(1\cdot05)^{7} = 1\cdot407$]

**13.** एक स्टार्ट-अप कम्पनी ने 5 वर्षों के लिए शेयरों में ₹ 3,00,000 का निवेश किया । दूसरे वर्ष के अन्त में, इस निवेश का मूल्य ₹ 3,50,000 था, तीसरे वर्ष के अन्त में, इस निवेश का मूल्य ₹ 3,80,000 तथा परिपक्वता पर इसका अंतिम मूल्य ₹ 4,50,000 हो गया । निवेश पर चक्रवृद्धि वार्षिक वृद्धि दर (CAGR) की गणना कीजिए । *4*

[दिया गया है : $(1\cdot5)^{1/5} = 1\cdot084$]



Get More Learning Materials Here : CLICK HERE www.studentbro.in

**9.** Ten cartons are taken at random from an automatic packing machine. The mean net weight of the ten cartons is 11·8 kg and standard deviation is 0·15 kg. Does the sample mean differ significantly from the intended mean of 12 kg ? *3*

[Given that for d.f. = 9, $t_{0\cdot05} = 2\cdot26$]

**10.** Madhu exchanged her old car valued at ₹ 1,50,000 with a new one priced at ₹ 6,50,000. She paid ₹ x as down payment and the balance in 20 monthly equal instalments of ₹ 21,000 each. The rate of interest offered to her is 9% p.a. Find the value of x. *3*

[Given that : $(1\cdot0075)^{-20} = 0\cdot86118985$]

## SECTION C

*Questions number **11** to **14** carry **4** marks each.*

**11.** In a certain culture of bacteria, the rate of increase of bacteria is proportional to the number present. It is found that there are 10,000 bacteria at the end of 3 hours and 40,000 bacteria at the end of 5 hours. Determine the number of bacteria present in the beginning. *4*

**12.** (a) Calculate the EMI under 'Flat Rate System' for a loan of ₹ 5,00,000 with 10% annual interest rate for 5 years. *4*

**OR**

(b) A machine costing ₹ 2,00,000 has effective life of 7 years and its scrap value is ₹ 30,000. What amount should the company put into a sinking fund earning 5% p.a., so that it can replace the machine after its usual life ? Assume that a new machine will cost ₹ 3,00,000 after 7 years. *4*

[Given that : $(1\cdot05)^{7} = 1\cdot407$]

**13.** A start-up company invested ₹ 3,00,000 in shares for 5 years. The value of this investment was ₹ 3,50,000 at the end of second year, ₹ 3,80,000 at the end of third year and on maturity, the final value stood at ₹ 4,50,000. Calculate the Compound Annual Growth Rate (CAGR) on the investment. *4*

[Given that : $(1\cdot5)^{1/5} = 1\cdot084$]



Get More Learning Materials Here : CLICK HERE www.studentbro.in

**14.** एक आहारविद् दो प्रकार के भोज्यों $F_1$ और $F_2$ को इस प्रकार मिलाना चाहता है कि मिश्रण में विटामिन A की मात्रा कम-से-कम 8 मात्रक और विटामिन C की कम-से-कम 10 मात्रक हों । भोज्य $F_1$ में प्रति किलोग्राम 2 मात्रक विटामिन A तथा 1 मात्रक विटामिन C की मात्रा सम्मिलित है, जबकि भोज्य $F_2$ में प्रति किलोग्राम 1 मात्रक विटामिन A तथा 2 मात्रक विटामिन C की मात्रा सम्मिलित है । भोज्य $F_1$ का खरीद मूल्य ₹ 5 प्रति किलोग्राम और भोज्य $F_2$ का खरीद मूल्य ₹ 7 प्रति किलोग्राम है ।

उपरोक्त जानकारी पर आधारित होते हुए, निम्न प्रश्नों का उत्तर दीजिए : *4*

(क) मिश्रण का न्यूनतम खरीद मूल्य ज्ञात करने हेतु, उपरोक्त समस्या के लिए एक रैखिक प्रोग्रामन समस्या बनाइए ।

(ख) मिश्रण का न्यूनतम खरीद मूल्य ज्ञात कीजिए ।



Get More Learning Materials Here : CLICK HERE www.studentbro.in

**14.** A dietician wishes to mix two types of foods $F_1$ and $F_2$ in such a way that the vitamin content of the mixture contains at least 8 units of vitamin A and 10 units of vitamin C. Food $F_1$ contains 2 units/kg of vitamin A and 1 unit/kg of vitamin C, while Food $F_2$ contains 1 unit/kg of vitamin A and 2 units/kg of vitamin C. It costs ₹ 5 per kg to purchase Food $F_1$ and ₹ 7 per kg to purchase Food $F_2$.

Based on the above information, answer the following questions : *4*

(a) To find out the minimum cost of such a mixture, formulate the above problem as a LPP.

(b) Determine the minimum cost of the mixture.



Get More Learning Materials Here : CLICK HERE www.studentbro.in

**Strictly Confidential: (For Internal and Restricted use only)**

**Senior Secondary School Term II Examination, 2022**

# Marking Scheme – MATHEMATICS (SUBJECT CODE – 041)

# (PAPER CODE – 465)

**General Instructions: -**

1. You are aware that evaluation is the most important process in the actual and correct assessment of the candidates. A small mistake in evaluation may lead to serious problems which may affect the future of the candidates, education system and teaching profession. To avoid mistakes, it is requested that before starting evaluation, you must read and understand the spot evaluation guidelines carefully.

2. **"Evaluation policy is a confidential policy as it is related to the confidentiality of the examinations conducted, Evaluation done and several other aspects. Its' leakage to public in any manner could lead to derailment of the examination system and affect the life and future of millions of candidates. Sharing this policy/document to anyone, publishing in any magazine and printing in News Paper/Website etc may invite action under IPC."**

3. Evaluation is to be done as per instructions provided in the Marking Scheme. It should not be done according to one's own interpretation or any other consideration. Marking Scheme should be strictly adhered to and religiously followed. **However, while evaluating, answers which are based on latest information or knowledge and/or are innovative, they may be assessed for their correctness otherwise and marks be awarded to them. In class-XII, while evaluating two competency-based questions, please try to understand given answer and even if reply is not from marking scheme but correct competency is enumerated by the candidate, marks should be awarded.**

4. The Head-Examiner must go through the first five answer books evaluated by each evaluator on the first day, to ensure that evaluation has been carried out as per the instructions given in the Marking Scheme. The remaining answer books meant for evaluation shall be given only after ensuring that there is no significant variation in the marking of individual evaluators.

5. Evaluators will mark (√) wherever answer is correct. For wrong answer 'X' be marked. Evaluators will not put right kind of mark while evaluating which gives an impression that answer is correct and no marks are awarded. **This is most common mistake which evaluators are committing.**

6. If a question has parts, please award marks on the right-hand side for each part. Marks awarded for different parts of the question should then be totalled up and written in the left-hand margin and encircled. This may be followed strictly.

7. If a question does not have any parts, marks must be awarded in the left-hand margin and encircled. This may also be followed strictly.

8. If a student has attempted an extra question, answer of the question deserving more marks should be retained and the other answer scored out.

9. No marks to be deducted for the cumulative effect of an error. It should be penalized only once.

10. A full scale of marks ____0 to 40_____ (example 0-40 marks as given in Question Paper) has to be used. Please do not hesitate to award full marks if the answer deserves it.

11. Every examiner has to necessarily do evaluation work for full working hours i.e., 8 hours every day and evaluate 30 answer books per day in main subjects and 35 answer books per day in other subjects (Details are given in Spot Guidelines). This is in view of the reduced syllabus and number of questions in question paper.



Get More Learning Materials Here : CLICK HERE www.studentbro.in

12. Ensure that you do not make the following common types of errors committed by the Examiner in the past :-
    - Leaving answer or part thereof unassessed in an answer book.
    - Giving more marks for an answer than assigned to it.
    - Wrong totalling of marks awarded on a reply.
    - Wrong transfer of marks from the inside pages of the answer book to the title page.
    - Wrong question wise totalling on the title page.
    - Wrong totalling of marks of the two columns on the title page.
    - Wrong grand total.
    - Marks in words and figures not tallying.
    - Wrong transfer of marks from the answer book to online award list.
    - Answers marked as correct, but marks not awarded. (Ensure that the right tick mark is correctly and clearly indicated. It should merely be a line. Same is with the X for incorrect answer.)
    - Half or a part of answer marked correct and the rest as wrong, but no marks awarded.
13. While evaluating the answer books if the answer is found to be totally incorrect, it should be marked as cross (X) and awarded zero (0) Marks.
14. Any unassessed portion, non-carrying over of marks to the title page, or totalling error detected by the candidate shall damage the prestige of all the personnel engaged in the evaluation work as also of the Board. Hence, in order to uphold the prestige of all concerned, it is again reiterated that the instructions be followed meticulously and judiciously.
15. The Examiners should acquaint themselves with the guidelines given in the Guidelines for spot Evaluation before starting the actual evaluation.
16. Every Examiner shall also ensure that all the answers are evaluated, marks carried over to the title page, correctly totalled and written in figures and words.
17. The Board permits candidates to obtain photocopy of the Answer Book on request in an RTI application and also separately as a part of the re-evaluation process on payment of the processing charges.



Get More Learning Materials Here : CLICK HERE www.studentbro.in

**MARKING SCHEME**

**Senior Secondary School Examination TERM–II, 2022**

# MATHEMATICS (Subject Code–241)

**[Paper Code: 465]**

**Maximum Marks: 40**

## Section – A

(Questions number **1** to **6** carry **2** marks each)

**1. (a) Evaluate:**

$$\int_0^1 \frac{xe^x}{(x+1)^2}dx$$

**Solution:**

**(a)**

$$\int_0^1 \frac{xe^x}{(x+1)^2}dx = \int_0^1 \frac{(x+1)-1}{(x+1)^2}e^x dx = \int_0^1 \left[\frac{1}{x+1} - \frac{1}{(x+1)^2}\right]dx \qquad [1]$$

$$= \left[\frac{1}{x+1}e^x\right]_0^1 = \frac{e-2}{2} \qquad \left[\frac{1}{2}+\frac{1}{2}\right]$$

**OR**

**1. (b) Solve the following differential equation:**

$$\frac{dy}{dx} = e^{x+y} + x^2e^y$$

**Solution:**

**(b)**

$$\frac{dy}{dx} = e^y(e^x + x^2)$$

$$\Rightarrow \quad \frac{dy}{e^y} = (e^x + x^2)dx \qquad [1]$$

$$\Rightarrow \quad -e^{-y} = e^x + \frac{1}{3}x^3 + C \qquad [1]$$

**2. Find the present value of a perpetuity of ₹18,000 payable at the end of 6 months, if the money is worth 8% p.a. compounded semi-annually.**

**Solution:**

Let P be the present value of the perpetuity.

Here, R = ₹18000 and $i = \frac{8}{100\times 2} = 0.04$ **[1]**



Get More Learning Materials Here : CLICK HERE www.studentbro.in

$\therefore\ P = \frac{R}{i} = \frac{18000}{0.4} = ₹4,50,000$ **[1]**

**3. (a) Find the effective rate which is equivalent to nominal rate of 10% p.a. compounded monthly.**
**[Given that: $(1{\cdot}00833)^{12} = 1{\cdot}1047$]**

**Solution:**

(a) Here, nominal rate = 10% and k =12

$\therefore$ Effective rate of interest = $\left(1 + \frac{r}{100k}\right)^k - 1$

$= \left(1 + \frac{10}{1200}\right)^{12} - 1 = (1.00833)^{12} - 1 = 0.1047$ $\left[1\frac{1}{2}\right]$

Hence, the effective rate of interest is 10.47% $\left[\frac{1}{2}\right]$

**OR**

**3. (b) Abhay bought a mobile phone for ₹30,000. The mobile phone is estimated to have a scrap value of ₹3,000 after a span of 3 years. Using the linear depreciation method, find the book value of the mobile phone at the end of 2 years.**

**Solution:**

(b) Here, original value of mobile phone (C) = ₹30,000

Scrap value of the phone (S) = ₹3,000

Useful life (n) = 3 years

Annual depreciation $\frac{C-S}{n} = \frac{30,000-3000}{3} = 9000$ **[1]**

$\therefore$ Book value of the mobile at the end of 2 years = ₹30000 − 2 × ₹9000 = ₹12000 **[1]**

**4. Consider the following hypothesis:**

$$H_0: \mu = 35$$
$$H_1: \mu \neq 35$$

**A sample of 81 items is taken whose mean is 37.5 and the standard deviation is 5. Test the hypothesis at 5% level of significance.**

**[*Given*: Critical value of Z for a two-tailed test at 5% level of significance is 1·96]**

**Solution:**

The question is not in conformity with the prescribed syllabus. Thus, 2 marks be given to each examinee.

**5. The following table shows the annual rainfall (in mm) recorded for Cherrapunji, Meghalaya:**

| Year | Rainfall (in mm) |
|---|---|



Get More Learning Materials Here : CLICK HERE www.studentbro.in

| 2001 | 1.2 |
|---|---|
| 2002 | 1.9 |
| 2003 | 2 |
| 2004 | 1.4 |
| 2005 | 2.1 |
| 2006 | 1.3 |
| 2007 | 1.8 |
| 2008 | 1.1 |
| 2009 | 1.3 |

**Solution:**

| Year | Rain fall (in mm) | 3 year moving total | 3 year moving average | **1** mark for 3-year moving totals + **1** mark for 3-year moving averages |
|---|---|---|---|---|
| 2001 | 1.2 | --- | --- | |
| 2002 | 1.9 | 5.1 | 1.7 | |
| 2003 | 2 | 5.3 | 1.77 | |
| 2004 | 1.4 | 5.5 | 1.83 | |
| 2005 | 2.1 | 4.8 | 1.6 | |
| 2006 | 1.3 | 5.2 | 1.73 | |
| 2007 | 1.8 | 4.2 | 1.4 | |
| 2008 | 1.1 | 4.2 | 1.4 | |
| 2009 | 1.3 | --- | | |

**6.** **Maximize $z = 3x + 4y$, if possible, subject to the constraints:**

$$x - y \le -1$$
$$-x + y \le 0$$
$$x, y \ge 0$$

**Solution:**

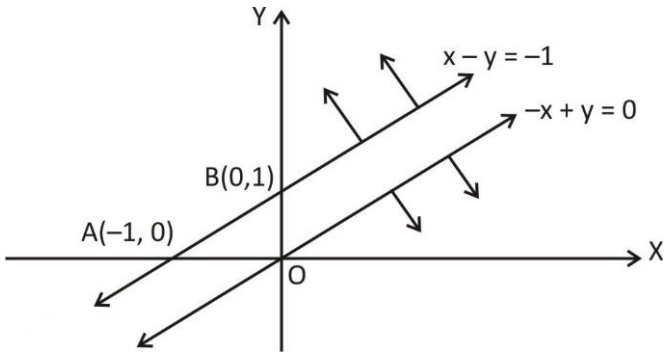

The graph of the given constraints is

**[1]**

Here, the feasible region is empty.

So, there exists no solution to the given LPP. **[1]**



Get More Learning Materials Here : CLICK HERE www.studentbro.in

## Section – B

(Questions number **7** to **10** carry 3 marks each)

**7. (a) The supply function of a commodity is 100p = (x + 20) ². Find the Producer's Surplus (PS), when the market price is ₹25.**

**Solution:**

**(a)** Here, $p_0 = 25$

Putting $p = p_0$ and $x = x_0$ in the given supply function $100p = (x + 20)^2$.

We have $x_0 = 30$ **[1]**

Thus,

Producer's surplus $= p_0x_0 - \int_0^{x_0} p\,dx = 750 - \frac{1}{100}\int_0^{30}(x+20)^2dx$ **[1]**

$=750 - \frac{1}{100}\left[\frac{1}{3}(x+20)^3\right]_0^{30}$

$= 750 - \frac{1}{300}[(50)^3 - (20)^3] = ₹\,360$ **[1]**

**OR**

**(b) Find:**

$$\int \frac{2x^2+1}{x^2-3x+2}dx$$

**Solution:**

**(b)** $I = \int \frac{2x^2+1}{x^2-3x+2}dx = \int(2 + \frac{6x-3}{x^2-3x+2})dx$ **[1]**

$= \int 2dx + \int\left[\frac{-3}{x-1} + \frac{9}{x-2}\right]dx$ {Using partial fractions} **[1]**

$= 2x - 3\,log|x-1| + 9\,log|x-2| + C$ **[1]**

**8. Fit a straight line trend by the method of least squares and find the trend value for the year 2008 for the following data:**

| Year | Production (in lakh tonnes) |
|---|---|
| 2001 | 30 |
| 2002 | 35 |
| 2003 | 36 |
| 2004 | 32 |
| 2005 | 37 |



Get More Learning Materials Here : CLICK HERE www.studentbro.in

| 2006 | 40 |
|---|---|
| 2007 | 36 |

**Solution:**

| Year | Production (Y) | Origin = 2004 (X) | $X^2$ | XY |
|---|---|---|---|---|
| 2001 | 30 | – 3 | 9 | –90 |
| 2002 | 35 | – 2 | 4 | –70 |
| 2003 | 36 | – 1 | 1 | –36 |
| 2004 | 32 | 0 | 0 | 0 |
| 2005 | 37 | 1 | 1 | 37 |
| 2006 | 40 | 2 | 4 | 80 |
| 2007 | 36 | 3 | 93 | 108 |
| | | | | |
| 2009 | $\sum Y = 246$ | $\sum XY = 0$ | $\sum X^2 = 28$ | $\sum XY = 29$ |

**[1]**

Trend equation is $Y_C = a + bX$; and

Normal equations are:

$$a = \frac{\Sigma Y}{n} = \frac{246}{7} = 35.14 \text{ ; and}$$

$$b = \frac{\Sigma XY}{\Sigma X^2} = \frac{29}{28} = 1.03$$

**[1]**

$\Rightarrow$ Trend equation is $Y_C = 35.14 + 1.03\,X$ $\left[\frac{1}{2}\right]$

Thus, trend value for 2008 is $[35.14 + 1.03(4)] = 39.26$ $\left[\frac{1}{2}\right]$

**9. Ten cartons are taken at random from an automatic packing machine. The mean net weight of the ten cartons is 11.8 kg and standard deviation is 0.15 kg. Does the sample mean differ significantly from the intended mean of 12 kg?**
**[Given that for d.f. = 9, $t_{0\cdot05} = 2\cdot26$]**

**Solution:**

We are given $n = 10$, $\bar{x} = 11.8$ kg and s = 0.15 kg

Let Null hypothesis be $H_0 = \mu = 12$ kg, and

Alternate hypothesis be $H_1$ ; $\mu \neq 12$ kg **[1]**



Get More Learning Materials Here : CLICK HERE www.studentbro.in

Under $H_0$, the test statistic is

$$t = \frac{\bar{x}-\mu}{\frac{s}{\sqrt{n-1}}} = \frac{11.8-12}{\frac{0.15}{3}} = -4$$ **[1]**

Since the tabulated value of t for *d.f.* = 9 is $t_{0.05} = 2.26$ and the calculated |t|

is much greater than the tabulated value, null hypothesis is rejected. Thus,

we conclude that the sample mean differs significantly from the intended mean of 12 kg. **[1]**

**10. Madhu exchanged her old car valued at ₹1,50,000 with a new one priced at ₹6,50,000. She paid ₹x as down payment and the balance in 20 monthly equal instalments of ₹21,000 each. The rate of interest offered to her is 9% p.a. Find the value of x.**
**[Given that: $(1{\cdot}0075)^{-20} = 0{\cdot}86118985$]**

**Solution:**

Here, $i = \frac{9}{1200} = 0.0075$, n = 20 and E = ₹ 21,000

P = ₹ (650000 – 150000 – x) = (500000 – $x$) **[1]**

By the reducing balance method, we have

$$E = \frac{Pi}{1-(1+i)^{-n}}$$ **[1]**

$$\Rightarrow \quad 21000 = \frac{(500000-x)(0.0075)}{1-(1.0075)^{-20}} = \frac{3750-0.0075x}{1-0.86118985} = \frac{3750-0.0075x}{0.1381015}$$ $\left[\frac{1}{2}\right]$

$$\Rightarrow \quad x = ₹\ 1,11,332$$ $\left[\frac{1}{2}\right]$

## Section – C

(Questions number **11** to **14** carry **4** marks each)

**11. In a certain culture of bacteria, the rate of increase of bacteria is proportional to the number present. It is found that there are 10,000 bacteria at the end of 3 hours and 40,000 bacteria at the end of 5 hours. Determine the number of bacteria present in the beginning.**

**Solution:**

Let P be the number of bacteria present in the culture after t hours. Then,

$$\frac{dP}{dt} \alpha P$$ **[1]**

$$\Rightarrow \quad \frac{dP}{dt} = kP$$

$$\Rightarrow \quad \int \frac{dP}{P} = \int kdt$$

$$\Rightarrow \quad log\, P = kt + C$$

$$\Rightarrow \quad P(t) = e^{kt+C} + \lambda e^{kt} \qquad \ldots. \text{(i)}$$ **[1]**

We are given that P(3) = 10000 and P(5) = 40000 we get

$$\lambda e^{k(3)} = 10000 \text{ and } \lambda e^{k(5)} = 40000 \quad \ldots \text{(ii)}$$

$$\Rightarrow \quad e^{2k} = 4, \text{ or } e^{k} = 2$$ **[1]**



Get More Learning Materials Here : CLICK HERE www.studentbro.in

From (ii), $\lambda = 1250$

Thus, from (i), we have

$P(t) = 1250(2)^t$

$\Rightarrow \quad P(t) = 1250(2)^0 = 1250$

Hence, there were 1250 bacteria present in the beginning. **[1]**

**12. (a) Calculate the EMI under 'Flat Rate System' for a loan of ₹5,00,000 with 10% annual interest rate for 5 years.**

**Solution:**

(a) Here, P = ₹500000

$I = 500000 \times \frac{10}{100} \times 5 =$ ₹ 250000 **[1]**

n = 5 years = 5 × 12 months = 60 months **[1]**

EMI $= \frac{P+I}{n} = \frac{500000+250000}{60}$ **[1]**

= ₹12500 **[1]**

**OR**

**12. (b) A machine costing ₹2,00,000 has effective life of 7 years and its scrap value is ₹30,000. What amount should the company put into a sinking fund earning 5% p.a., so that it can replace the machine after its usual life? Assume that a new machine will cost ₹ 3,00,000 after 7 years.**

**[Given that: $(1{\cdot}05)^7 = 1{\cdot}407$]**

**Solution:**

(b) Cost of new machine = ₹300000; scrap value = ₹30000

$\Rightarrow$ Money required to buy new machine after 7 years is

₹ (300000 – 30000) = ₹ 270000 **[1]**

So, A = ₹ 270000, i = 0.05 and n = 7

Using the formula: $A = R\left[\frac{(1+i)^n-1}{i}\right]$ **[1]**

$\Rightarrow \quad 270000 = R\left[\frac{(1.05)^7-1}{0.05}\right]$

$\Rightarrow \quad R = \frac{270000\times0.05}{0.407} =$ ₹33169.33 **[1+1]**

Hence, the company should put ₹ 33169.33 into sinking fund.

**13. A start-up company invested ₹3,00,000 in shares for 5 years. The value of this investment was ₹3,50,000 at the end of second year, ₹3,80,000 at the end of third year and on maturity, the final value stood at ₹4,50,000. Calculate the Compound Annual Growth Rate (CAGR) on the investment.**
**[Given that: $(1{\cdot}5)^{1/5} = 1{\cdot}084$]**



Get More Learning Materials Here : CLICK HERE www.studentbro.in

**Solution:**

Here, initial value of investment ($V_i$) = ₹ 300000

Final value of investment ($V_{fi}$) = ₹ 450000 **[1]**

and n = 5 years.

Now, $i = \left(\frac{V_f}{V_i}\right)^{1/n} - 1$

$\Rightarrow \quad i = \left(\frac{450000}{300000}\right)^{1/5} - 1 = (1.5)^{1/5} - 1 = 1.084 - 1 = 0.084$ **[1+1]**

$\Rightarrow$ CAGR (%) = 8.4%

Thus, the compound annual growth rate is 8.4%. **[1]**

**14. A dietician wishes to mix two types of foods $F_1$ and $F_2$ in such a way that the vitamin content of the mixture contains at least 8 units of vitamin A and 10 units of vitamin C. Food $F_1$ contains 2 units/kg of vitamin A and 1 unit/kg of vitamin C, while Food $F_2$ contains 1 unit/kg of vitamin A and 2 units/kg of vitamin C. It costs ₹5 per kg to purchase Food F1 and ₹7 per kg to purchase Food $F_2$.**

**Based on the above information, answer the following questions:**

**(a) To find out the minimum cost of such a mixture, formulate the above problem as a LPP.**

**(b) Determine the minimum cost of the mixture.**

**Solution:**

Let the mixture contain x kg of food $F_1$ and y kg of food $F_2$. Then, LPP becomes

(a) Minimize Z = 5x + 7y $\left[\frac{1}{2}\right]$

Subject to the constraints

$2x + y \geq 8$

$x + 2y \geq 10$

$x \geq 0, y \geq 0$ **[1]**

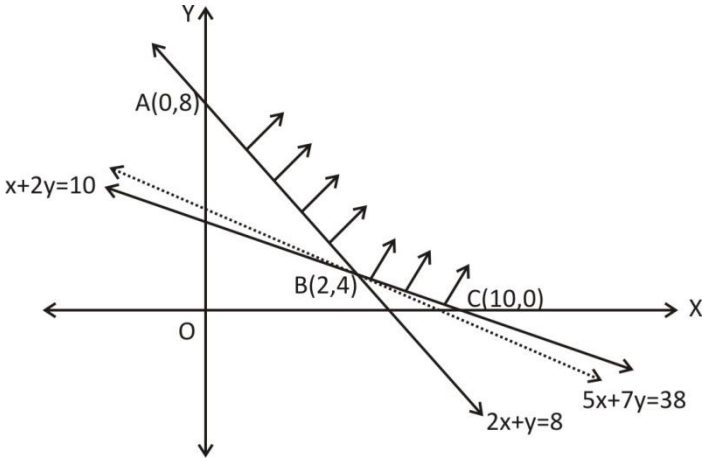


(b) The corner points are A(0, 8), B(2,4) and C (10, 0). **[1]**



Get More Learning Materials Here : CLICK HERE www.studentbro.in

The value of Z at these corner points are

$Z_A = 56$; $Z_B = 38$; $Z_C = 50$ $\left[\frac{1}{2}\right]$

Since the feasible region is unbounded, we draw the graph of

$5x + 7y < 38$.

As the graph of $5x + 7y < 38$ does not have any point common with the Feasible region, so the minimum cost of the mixture is ₹ 38. **[1]**

---



Get More Learning Materials Here : CLICK HERE www.studentbro.in